Read a weather graph

Grade 2 Science Worksheet

Graph the weather for ten days, then answer the questions.

	1	2	3	4	5	6	7	8	9	10	**total**
windy 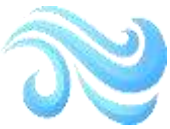											
sunny 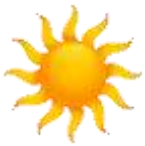											
cloudy 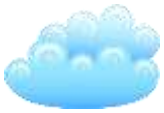											
rainy 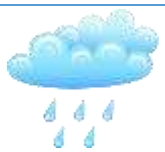											
snowy 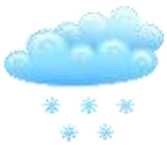											

Which weather happened the most? _____

Which weather happened the least? _____

How many days was it sunny? _____

There were more _____ days than _____.

My favorite weather day was _____ because

_____.

© www.k5learning.com